I Spy 3D Shapes

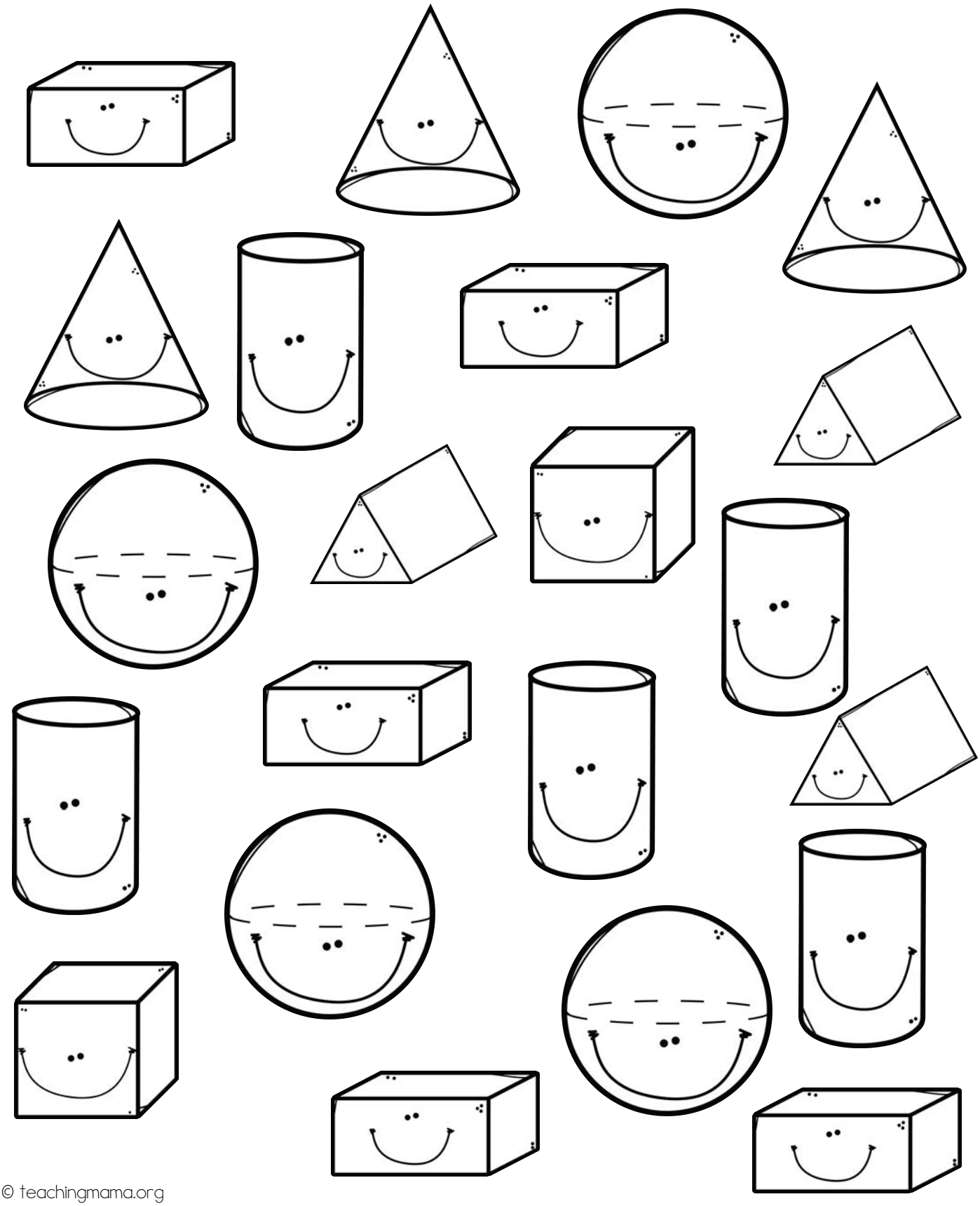

© teachingmama.org

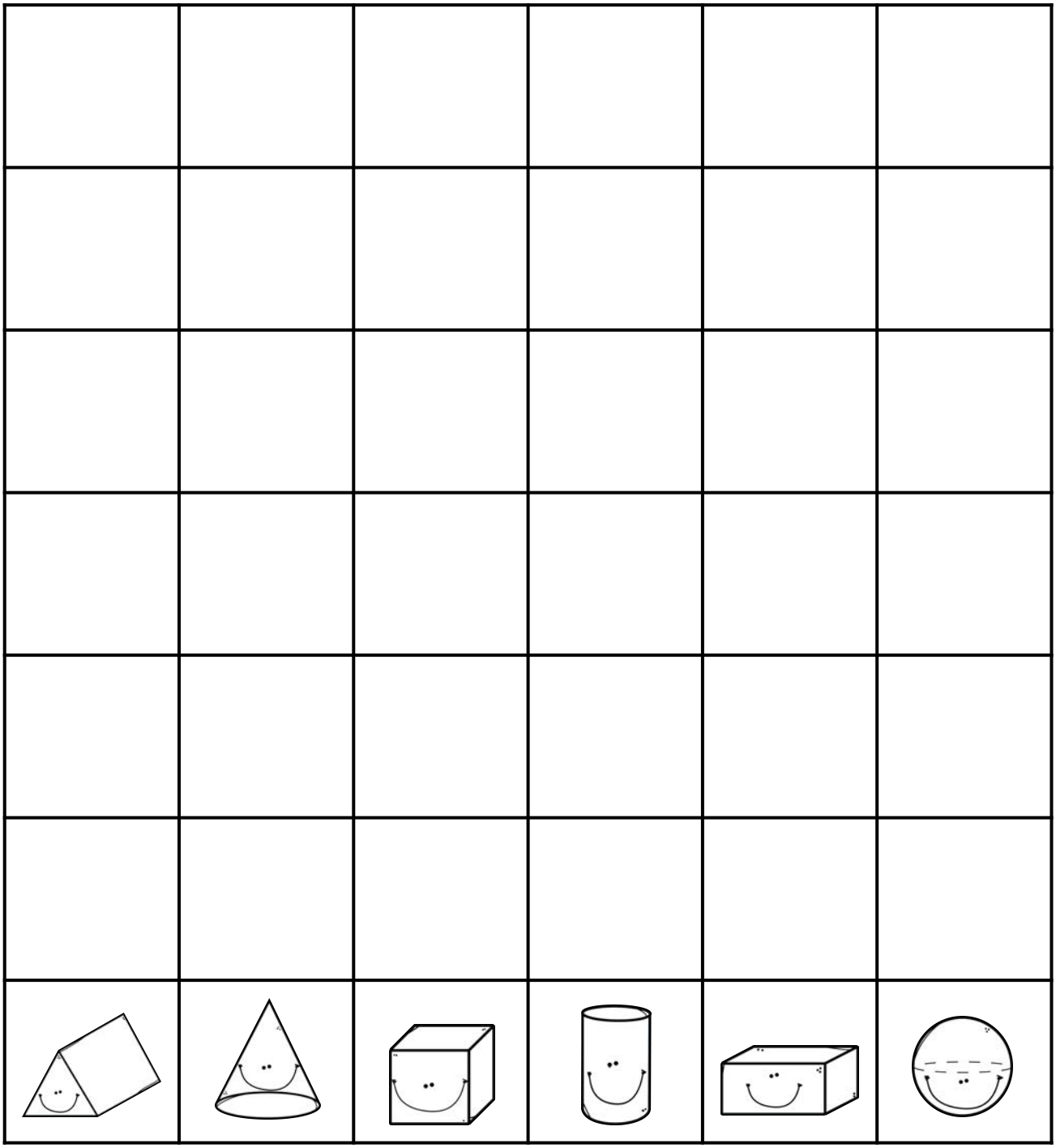

Graph the Shapes

Look at the I Spy shapes page. Every time you see an object with one of the shapes, color a square. See which shape has the most!

© teachingmama.org

Graph the Shapes Data

Answer these questions using the graph on the previous page.

1. Which shape had the most?

_____

2. Which shape had the least?

_____

3. Which shapes had the same amount?

_____

_____

4. How many more spheres are there than cubes?

_____

5. Which is your favorite shape?

_____

© teachingmama.org